

## PART-I

# IQ (MENTAL ABILITY)

This section contains **20** Multiple Choice Questions. Each question has four choices (1), (2), (3) and (4) out of which ONLY ONE is correct.

1.	Which of the following (1) Money	words will come second (2) Marry	l in the English dictionar (3) Margin	y? (4) Month
2.	Choose the word whic (1) Sun	h is least like the other w (2) Moon	ords. (3) Mars	(4) Universe
3.	If Ram is facing South direction is he facing r (1) South-West	· -	80° clockwise and then 9 (3) North-West	90° anticlockwise. In which (4) North-East
4.	Insert the missing num 97, ?, 59, 43, 29, 17 (1) 74	ber in the given series : (2) 79	(3) 78	(4) 77
5.		four are alike in a certai		oup. Which is the one that (4) Apple
6.	In English alphabet ser (1) O	ries which letter is 8 <sup>th</sup> to 1 (2) J	the right of 2 <sup>rd</sup> from left? (3) R	(4) L
7.		ards South then tuming t ning to his left he walks 1 (2) 20 m		. Then tuming to his left he 1 starting position? (4) 60 m
8.		four alternatives are giv tly matches with the min (2) YSATMAT		d. You have to select one question. (4) YSATNAF
9.		age, GERMINATION is v	vritten as IMGRENNOAI (2) DRRICOOENTA (4) DRCOOIRENTA	T. How is COORDINATER
10.	A clock is showing 9 towards which directio (1) South	Notes and the second seco	nting towards East ther (3) West	n minute hand is pointing (4) East
11.	Choose the correct min 56p7uR (1) Ru7P65	rror image of given comt (2) u56p7u	oination. נפסעות (3) נפט	(4) 79 <sub>d</sub> ∠nช
12.				(4) 3, 2, 1, 5, 4
				e en en en en en en en en

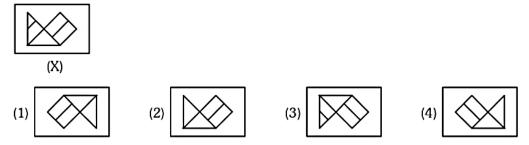


13. Following question consists of four figures marked A, B, C and D called problem figures. Following by four other figures marked 1, 2, 3 and 4 called the answer figures. Select a figure from amongst the answer figures which will continue the same series.

1	*	+	×
Α	В	С	D

¥	×	1	¥
(1)	(2)	(3)	(4)

**14.** Choose the correct water image of figure (X) :



- **15.** How many 2's are there which are preceded by 3? 5932174269746132874138347256774395820187463 (1) Four (2) Five (3) Three (4) Two
- 16. Following question consists of five figures marked A, B, C, D and E called problem figures. Following by four other figures marked 1, 2, 3 and 4 called the answer figures. Select a figure from amongst the answer figures which will complete the given series.

Problem figure



Choose the venn diagram which best illustrates the three given classes : 17. Table, Funiture, Potato





(3)
-----



- Choose the correct water image of given combination : ARJ1487 18. (1) ARJ1487 (5) ARJ1487 (3) ARJ1487 (4) ARJ1487
- **19.** In the given question, arrange the given words in a meaningful sequence and then choose the most appropriate sequence from amongst the alternatives provided below question.

	1. Funeral	2. Birth	3. Education	4. Marriage	5. Death
	(1) 4, 5, 3, 1, 2		(2) 2, 3, 4, 5, 1		
	(3) 1, 5, 4, 2, 3		(4) 1, 3, 4, 5, 2		
0	Choose the years diagr	am which best illustrates	the three given classes :		

20. Choose the venn diagram which best illustrates the three given classes : Whale, Fishes, Crocodile





## PART-II SECTION-A : PHYSICS

This section contains **12** *Multiple Choice Questions*. Each question has four choices (1), (2), (3) and (4) out of which ONLY ONE is correct.

	( )			
21.	Convert 10 m into cm (1) 1 cm	(2) 10 cm	(3) 0.01 cm	(4) 1000 cm
22.	The pollution caused b (1) Water pollution (3) Soil pollution	y gases like carbon mon	oxide, sulphur dioxide et (2) Air pollution (4) Noise pollution	ic is called
23.	SI unit of mass is - (1) Gram	(2) Milligram	(3) Kilogram	(4) None of these
24.	The movement of eart (1) Rotation	h on its axis is called- (2) Revolution	(3) Volcano	(4) None of these
25.	400 m is (1) 40 km	(2) 0.4 km	(3) 400 km	(4) 4 km
26.	5	earth's crust is called (2) Earthquake	(3) Rain	(4) None of these
27.	Ship floats on water du (1) Buoyancy	ie to - (2) Sound	(3) Magic	(4) None of these
28.	The outer hard surface (1) Core	of earth is called (2) Mantle	(3) Crust	(4) None of these
29.	Which is correct order? (1) $1 \text{ km} > 1 \text{ mm} > 1 \text{ cm} > 1 \text{ m}$ (3) $1 \text{ m} > 1 \text{ km} > 1 \text{ cm} > 1 \text{ mm}$		(2) 1 km > 1 m > 1 cm > 1 mm (4) 1 cm > 1 m > 1 km > 1 mm	
30.	Knife is an example: (1) Screw	(2) Wheel and axle	(3) Wedge	(4) None of these
31.	The change in season i (1) Rotation of earth (3) Gravity of earth	is due to -	(2) Revolution of earth (4) None of these	
32.	Energy of moving wind (1) Electrical energy (3) Solar energy	d or flowing water is cha	nged intoat elect (2) Chemical energy (4) None of these	ricity generation stations.



### **SECTION-B** : CHEMISTRY

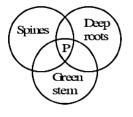
This section contains **11** *Multiple Choice Questions*. Each question has four choices (1), (2), (3) and (4) out of which ONLY ONE is correct. **33.** Matter consists of tiny particles termed as

	(1) Matter	(2) Atoms	(3) Ions	(4) None of the these
34.	Which of the following (1) Orange juice	is an example of solid? (2) Book	(3) Air	(4) Cold drink
35.	Which of the following (1) Stones	are converted into fragme (2) Sand	ents because of winds, ra (3) Rocks	ins, ice and even sunlight? (4) Pebbles
36.	One of water co (1) Molecule	ontains two hydrogen an (2) Element	id one oxygen atoms. (3) Compound	(4) Drop
37.	Least intermolecular fo (1) Solids	rces are found in (2) Liquids	(3) Gases	(4) Fluids
38.	Which of the following (1) Block of wood	are not easily compressi (2) Iron nails	ble? (3) Wall	(4) All of these
39.	The process of adding (1) Chlorination	chlorine in water to kill g (2) Decantation	erms is (3) Distillation	(4) Sublimation
40.		t does not form a differe (2) Physical change		d a (4) None of these
41.	Hot, liquid rocks spews (1) Ash	out of an erupting volca (2) Lava	ano is called (3) Carbon dioxide	(4) None of these
42.	Layers of air surroundi (1) The universe	ng the earth forms (2) Space		(4) A galaxy
43.	Which of the following (1) Silt, Sand, Gravel, (3) Silt, sand, clay, grav		order of increasing of pa (2) Clay, silt, sand, grav (4) Silt, day, sand, grav	vel

#### **SECTION-C : BIOLOGY**

This section contains **12** Multiple Choice Questions. Each question has four choices (1), (2), (3) and (4) out of which ONLY ONE is correct.

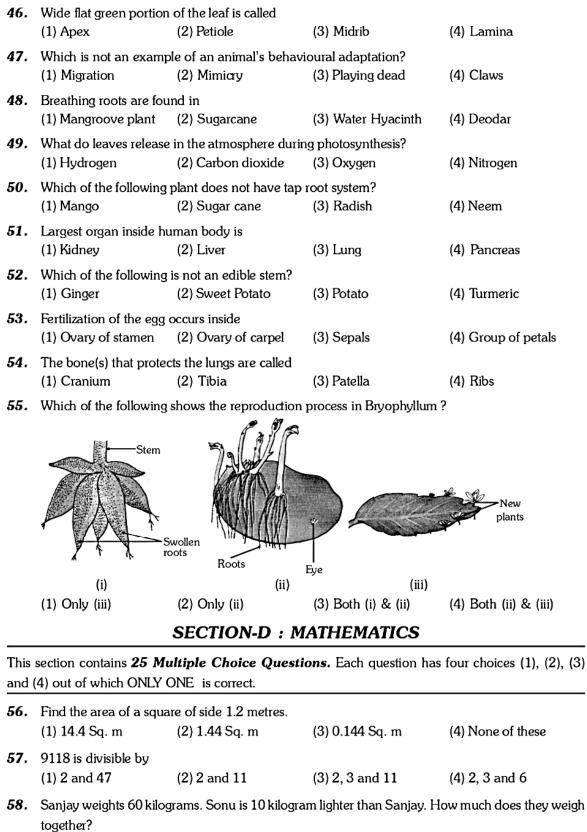
- 44. An adaptation is
  - (1) A place where an organism lives
  - (2) A characteristic that improves an organism's ability to survive
  - (3) A stage in an animal's life cycle
  - (4) None of these
- 45. Identify 'P' in the figure given below



(3) Cactus

(4) Neem





(1) 110 kg (2) 100 kg (3) 120 kg (4) 130 kg

Page 5 of 8

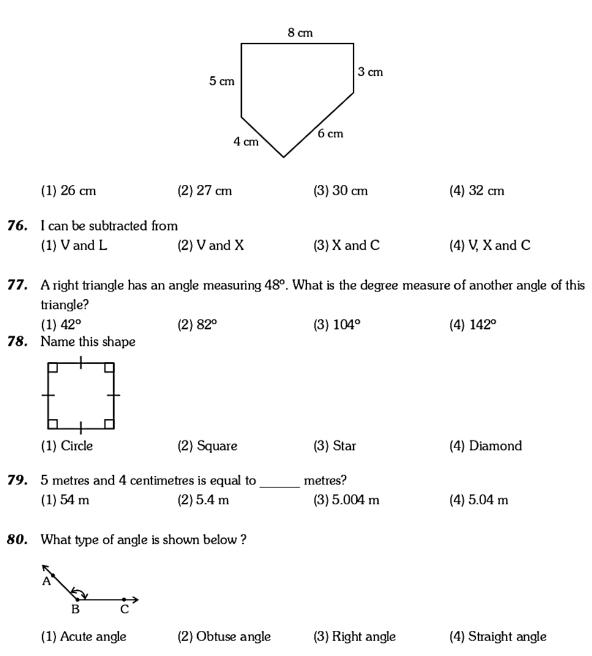


(1) 121 Sq. cm (2) 111 Sq. cm (3) 100 Sq. cm (4) 110 Sq. cm   60. The difference between the place value and face value of 4 in 356945 is (1) 36 (2) 0 (3) 34 (4) 44   61. Which of the following pair is co-prime ? (1) 23, 115 (2) 29, 31 (3) 17, 51 (4) 18, 90   62. The chair is 4.4 kilograms. How many grams does it weigh? (1) 44 grams (2) 440 grams (3) 4400 grams (4) 44000 grams   63. The product of the successor and predecessor of 101 is (1) 10200 (2) 9980 (3) 1099 (4) 9700   64. A triangle with one right angle and two acute angles is called (1) Right angled triangle (2) Acute-angled triangle   (3) Obtuse angled triangle (2) 27210 (3) 73545 (4) 45635   65. Which one of the following numbers is divisible by 6 ? (1) Right angle (2) Obtuse angle (3) Reflex angle (4) Straight angle   67. A room is 2.5 m long and 5.5 m wide. Its area is (1) 14.75 Sq. m (2) 12.75 Sq. m (3) 110 centimeters (4) 1100 centimeters   69. Given that A = 908010, B = 908001, C = 908100, D = 9080101, then which of the following option is true ? (1) 0.11 centimeters (2) D > C > B > A (3) B < A < C < D (4) None of these   70. How many triangles can be seen in this drawing	59.	The perimeter of a squ			
(1) 36(2) 0(3) 34(4) 4461. Which of the following pair is co-prime ? (1) 23, 115(2) 29, 31(3) 17, 51(4) 18, 9062. The chair is 4.4 kilograms. How many grams does it weigh? (1) 44 grams(2) 440 grams(3) 4400 grams(4) 44000 grams63. The product of the successor and predecessor of 101 is (1) 10200(2) 9980(3) 1099(4) 970064. A triangle with one right angle and two acute angles is called (1) Right angled triangle(2) Acute-angled triangle (2) Acute-angled triangle (3) Obtuse angled triangle(4) None of these65. Which one of the following numbers is divisible by 6 ? (1) 27310(2) 27210(3) 73545(4) 4563566. If an angle measures 290°, then it is a/an (1) Right angle(2) Obtuse angle(3) Reflex angle(4) Straight angle67. A room is 2.5 m long and 5.5 m wide. Its area is (1) 14.75 Sq. m(2) 12.75 Sq. m(3) 137.5 Sq. m(4) 13.75 Sq. m68. Which is equivalent to 11 meters ? (1) 0.11 centimeters(2) D > C > B > A(3) B < A < C < D(4) None of the following option is true ? (1) C > D > A > B(2) D > C > B > A(3) B < A < C < D(4) None of these70. How many triangles can be seen in this drawing? (2) 5 (3) 6 (4) 7(3) 10(4) 2(4) 271. Number of factors of 36 are (1) 9(2) 8(3) 10(4) 272. The number of ptimes between 80 and 90 is (1) 0(2) 1(3) 2(4) 3		(1) 121 Sq. cm	(2) 111 Sq. cm	(3) 100 Sq. cm	(4) 110 Sq. cm
61. Which of the following pair is co-prime ? (1) 23, 115 (2) 29, 31 (3) 17, 51 (4) 18, 90 62. The chair is 4.4 kilograms. How many grams does it weigh? (1) 44 grams (2) 440 grams (3) 4400 grams (4) 44000 grams 63. The product of the successor and predecessor of 101 is (1) 10200 (2) 9980 (3) 1099 (4) 9700 64. A triangle with one right angle and two acute angles is called (1) Right angled triangle (2) Acute-angled triangle (3) Obtuse angled triangle (4) None of these 65. Which one of the following numbers is divisible by 6 ? (1) 27310 (2) 27210 (3) 73545 (4) 45635 66. If an angle measures 290°, then it is a/an (1) Right angle (2) Obtuse angle (3) Reflex angle (4) Straight angle 67. A room is 2.5 m long and 5.5 m wide. Its area is (1) 14.75 Sq. m (2) 12.75 Sq. m (3) 137.5 Sq. m (4) 13.75 Sq. m 68. Which is equivalent to 11 meters ? (1) 0.11 centimeters (2) 1.1 centimeters (3) 110 centimeters (4) 1100 centimeters 69. Given that A = 908010, B = 908001, C = 908100, D = 9080101, then which of the following option is true ? (1) C > D > A > B (2) D > C > B > A (3) B < A < C < D (4) None of these 70. How many triangles can be seen in this drawing? (1) 3 (2) 5 (3) 6 (4) 7 71. Number of factors of 36 are (1) 9 (2) 8 (3) 10 (4) 2 72. The number of primes between 80 and 90 is (1) 0 (2) 1 (3) 2 (4) 3	60.	The difference betweer	n the place value and fac	e value of 4 in 356945 is	5
(1) 23, 115 (2) 29, 31 (3) 17, 51 (4) 18, 90   62. The chair is 4.4 kilograms. How many grams does it weigh? (1) 44 grams (2) 440 grams (3) 4400 grams (4) 44000 grams   63. The product of the successor and predecessor of 101 is (1) 10200 (2) 9980 (3) 1099 (4) 9700   64. A triangle with one right angle and two acute angles is called (1) Right angled triangle (2) Acute-angled triangle   (3) Obtuse angled triangle (4) None of these (4) 45635   65. Which one of the following numbers is divisible by 6 ? (1) 27310 (2) 27210 (3) 73545 (4) 45635   66. If an angle measures 290°, then it is a/an (1) Right angle (2) Obtuse angle (3) 137.5 Sq. m (4) 13.75 Sq. m   67. A room is 2.5 m long and 5.5 m wide. Its area is (1) 0.11 centimeters (2) 11. centimeters (3) 110 centimeters (4) 1100 centimeters   69. Given that A = 908010, B = 908001, C = 908100, D = 9080101, then which of the following option is true ? (1) 3 (2) 5 (3) B < A < C < D (4) None of these   70. How many triangles can be seen in this drawing? (1) 3 (2) 2 (3) 10 (4) 2   71. Number of factors of 36 are (1) 9 (2) 8 (3) 10 (4) 2		(1) 36	(2) 0	(3) 34	(4) 44
(1) 23, 115 (2) 29, 31 (3) 17, 51 (4) 18, 90   62. The chair is 4.4 kilograms. How many grams does it weigh? (1) 44 grams (2) 440 grams (3) 4400 grams (4) 44000 grams   63. The product of the successor and predecessor of 101 is (1) 10200 (2) 9980 (3) 1099 (4) 9700   64. A triangle with one right angle and two acute angles is called (1) Right angled triangle (2) Acute-angled triangle   (3) Obtuse angled triangle (4) None of these (4) 45635   65. Which one of the following numbers is divisible by 6 ? (1) 27310 (2) 27210 (3) 73545 (4) 45635   66. If an angle measures 290°, then it is a/an (1) Right angle (2) Obtuse angle (3) 137.5 Sq. m (4) 13.75 Sq. m   67. A room is 2.5 m long and 5.5 m wide. Its area is (1) 0.11 centimeters (2) 11. centimeters (3) 110 centimeters (4) 1100 centimeters   69. Given that A = 908010, B = 908001, C = 908100, D = 9080101, then which of the following option is true ? (1) 3 (2) 5 (3) B < A < C < D (4) None of these   70. How many triangles can be seen in this drawing? (1) 3 (2) 2 (3) 10 (4) 2   71. Number of factors of 36 are (1) 9 (2) 8 (3) 10 (4) 2	61.	Which of the following	pair is co-prime ?		
(1) 44 grams(2) 440 grams(3) 4400 grams(4) 44000 grams63. The product of the successor and predecessor of 101 is (1) 10200(2) 9980(3) 1099(4) 970064. A triangle with one right angle and two acute angles is called (1) Right angled triangle(2) Acute-angled triangle (3) Obtuse angled triangle(2) Acute-angled triangle65. Which one of the following numbers is divisible by 6 ? (1) 27310(2) 27210(3) 73545(4) 4563566. If an angle measures 290°, then it is a/an (1) Right angle(2) Obtuse angle(3) Reflex angle(4) Straight angle67. A room is 2.5 m long and 5.5 m wide. Its area is (1) 14.75 Sq. m(3) 110 centimeters(4) 13.75 Sq. m68. Which is equivalent to 11 meters ? (1) 0.11 centimeters(2) D > C > B > A(3) B < A < C < D(4) None of these69. Given that A = 908010, B = 908001, C = 908100, D = 9080101, then which of the following option is true ? (1) C > D > A > B(2) D > C > B > A(3) B < A < C < D(4) None of these70. How many triangles can be seen in this drawing? (1) 3 (2) 5 (3) 6 (4) 7(3) 10(4) 271. Number of factors of 36 are (1) 9 (2) 8 (2) 1(3) 10(4) 272. The number of primes between 80 and 90 is (1) 0(2) 1(3) 2(4) 3				(3) 17, 51	(4) 18, 90
(1) 44 grams(2) 440 grams(3) 4400 grams(4) 44000 grams63. The product of the successor and predecessor of 101 is (1) 10200(2) 9980(3) 1099(4) 970064. A triangle with one right angle and two acute angles is called (1) Right angled triangle(2) Acute-angled triangle (3) Obtuse angled triangle(2) Acute-angled triangle65. Which one of the following numbers is divisible by 6 ? (1) 27310(2) 27210(3) 73545(4) 4563566. If an angle measures 290°, then it is a/an (1) Right angle(2) Obtuse angle(3) Reflex angle(4) Straight angle67. A room is 2.5 m long and 5.5 m wide. Its area is (1) 14.75 Sq. m(3) 110 centimeters(4) 13.75 Sq. m68. Which is equivalent to 11 meters ? (1) 0.11 centimeters(2) D > C > B > A(3) B < A < C < D(4) None of these69. Given that A = 908010, B = 908001, C = 908100, D = 9080101, then which of the following option is true ? (1) C > D > A > B(2) D > C > B > A(3) B < A < C < D(4) None of these70. How many triangles can be seen in this drawing? (1) 3 (2) 5 (3) 6 (4) 7(3) 10(4) 271. Number of factors of 36 are (1) 9 (2) 8 (2) 1(3) 10(4) 272. The number of primes between 80 and 90 is (1) 0(2) 1(3) 2(4) 3	62	The chair is 1.4 kilogra	ume How many grame d	oes it weigh?	
(1) 10200(2) 9980(3) 1099(4) 970064. A triangle with one right angle and two acute angles is called (1) Right angled triangle(2) Acute-angled triangle(3) Obtuse angled triangle(4) None of these65. Which one of the following numbers is divisible by 6 ? (1) 27310(2) 27210(3) 73545(4) 4563566. If an angle measures 290°, then it is a/an (1) Right angle(2) Obtuse angle(1) Right angle(2) Obtuse angle(3) Reflex angle(4) Straight angle67. A room is 2.5 m long and 5.5 m wide. Its area is (1) 14.75 Sq. m(3) 137.5 Sq. m(4) 13.75 Sq. m(2) 12.75 Sq. m(3) 110 centimeters(4) 1100 centimeters68. Which is equivalent to 11 meters ? (1) 0.11 centimeters(3) 110 centimeters(4) 100 centimeters(2) D > C > B > A(3) B < A < C < D(4) None of these70. How many triangles can be seen in this drawing? (1) 3 (2) 5 (3) 6 (4) 7(3) 1071. Number of factors of 36 are (1) 9(2) 1(1) 9(2) 8(3) 10(4) 272. The number of primes between 80 and 90 is (1) 0(1) 0(2) 1(3) 2(4) 3(4) 3	02.	20 2 2 2 2 2 2 2 2 2 2 2 2 2 2 2 2 2 2		and the second	(4) 44000 grams
(1) 10200(2) 9980(3) 1099(4) 970064. A triangle with one right angle and two acute angles is called (1) Right angled triangle(2) Acute-angled triangle(3) Obtuse angled triangle(4) None of these65. Which one of the following numbers is divisible by 6 ? (1) 27310(2) 27210(3) 73545(4) 4563566. If an angle measures 290°, then it is a/an (1) Right angle(2) Obtuse angle(1) Right angle(2) Obtuse angle(3) Reflex angle(4) Straight angle67. A room is 2.5 m long and 5.5 m wide. Its area is (1) 14.75 Sq. m(3) 137.5 Sq. m(4) 13.75 Sq. m(2) 12.75 Sq. m(3) 110 centimeters(4) 1100 centimeters68. Which is equivalent to 11 meters ? (1) 0.11 centimeters(3) 110 centimeters(4) 100 centimeters(2) D > C > B > A(3) B < A < C < D(4) None of these70. How many triangles can be seen in this drawing? (1) 3 (2) 5 (3) 6 (4) 7(3) 1071. Number of factors of 36 are (1) 9(2) 1(1) 9(2) 8(3) 10(4) 272. The number of primes between 80 and 90 is (1) 0(1) 0(2) 1(3) 2(4) 3(4) 3					
64. A triangle with one right angle and two acute angles is called (1) Right angled triangle (3) Obtuse angled triangle (3) Obtuse angled triangle (1) 27310 (2) 27210 (2) 27210 (3) 73545 (4) 4563565. Which one of the following numbers is divisible by 6 ? (1) 27310 (1) 27310 (2) 27210 (3) 73545 (4) 4563566. If an angle measures 290°, then it is a/an (1) Right angle (2) Obtuse angle (3) Reflex angle (3) Reflex angle (4) Straight angle67. A room is 2.5 m long and 5.5 m wide. Its area is (1) 14.75 Sq. m (2) 12.75 Sq. m (3) 137.5 Sq. m (4) 13.75 Sq. m68. Which is equivalent to 11 meters ? (1) 0.11 centimeters (2) 1.1 centimeters (3) 110 centimeters (4) 1100 centimeters69. Given that A = 908010, B = 908001, C = 908100, D = 9080101, then which of the following option is true ? (1) C > D > A > B (2) D > C > B > A (3) B < A < C < D (4) None of these70. How many triangles can be seen in this drawing? (1) 3 (2) 5 (3) 6 (4) 771. Number of factors of 36 are (1) 9 (2) 8 (3) 10 (4) 272. The number of primes between 80 and 90 is (1) 0 (2) 1 (2) 1 (3) 2 (4) 3	63.	And the second sec			(4) 9700
(1) Right angled triangle(2) Acute-angled triangle(3) Obtuse angled triangle(4) None of these <b>65.</b> Which one of the following numbers is divisible by 6? (1) 27310(2) 27210(3) 73545(4) 45635 <b>66.</b> If an angle measures 290°, then it is a/an (1) Right angle(2) Obtuse angle(3) Reflex angle(4) Straight angle <b>67.</b> A room is 2.5 m long and 5.5 m wide. Its area is (1) 14.75 Sq. m(2) 12.75 Sq. m(3) 137.5 Sq. m(4) 13.75 Sq. m <b>68.</b> Which is equivalent to 11 meters ? (1) 0.11 centimeters(3) 110 centimeters <b>69.</b> Given that A = 908010, B = 908001, C = 908100, D = 9080101, then which of the following option is true ? (1) C > D > A > B(2) D > C > B > A <b>70.</b> How many triangles can be seen in this drawing? (1) 3 (2) 5 (3) 6 (4) 7(3) 10(4) 2 <b>71.</b> Number of factors of 36 are (1) 9(2) 8(3) 10(4) 2 <b>72.</b> The number of primes between 80 and 90 is (1) 0(3) 2(4) 3		(1) 10200	(2) >>>>	(0) 1000	(1) > 100
(3) Obtuse angled triangle(4) None of these <b>65.</b> Which one of the following numbers is divisible by 6? (1) 27310(2) 27210(3) 73545(4) 45635 <b>66.</b> If an angle measures 290°, then it is a/an (1) Right angle(2) Obtuse angle(3) Reflex angle(4) Straight angle <b>67.</b> A room is 2.5 m long and 5.5 m wide. Its area is (1) 14.75 Sq. m(2) 12.75 Sq. m(3) 137.5 Sq. m(4) 13.75 Sq. m <b>68.</b> Which is equivalent to 11 meters ? (1) 0.11 centimeters(2) 1.1 centimeters(3) 110 centimeters(4) 1100 centimeters <b>69.</b> Given that A = 908010, B = 908001, C = 908100, D = 9080101, then which of the following option is true ? (1) C > D > A > B(2) D > C > B > A(3) B < A < C < D(4) None of these <b>70.</b> How many triangles can be seen in this drawing? (1) 3 (2) 5 (3) 6 (4) 7(3) 10(4) 2 <b>71.</b> Number of factors of 36 are (1) 9(2) 8(3) 10(4) 2 <b>72.</b> The number of primes between 80 and 90 is (1) 0(3) 2(4) 3	64.		-	-	de .
(1) 27310 (2) 27210 (3) 73545 (4) 45635   66. If an angle measures 290°, then it is a/an (1) Right angle (2) Obtuse angle (3) Reflex angle (4) Straight angle   67. A room is 2.5 m long and 5.5 m wide. Its area is (1) 14.75 Sq. m (2) 12.75 Sq. m (3) 137.5 Sq. m (4) 13.75 Sq. m   68. Which is equivalent to 11 meters? (1) 0.11 centimeters (2) 1.1 centimeters (3) 110 centimeters (4) 1100 centimeters   69. Given that A = 908010, B = 908001, C = 908100, D = 9080101, then which of the following option is true? (1) C > D > A > B (2) D > C > B > A (3) B < A < C < D (4) None of these   70. How many triangles can be seen in this drawing? (1) 3 (2) 5 (3) 6 (4) 7 (3) 10 (4) 2   71. Number of factors of 36 are (1) 9 (2) 8 (3) 10 (4) 2   72. The number of primes between 80 and 90 is (1) 0 (2) 1 (3) 2 (4) 3					je.
(1) 27310 (2) 27210 (3) 73545 (4) 45635   66. If an angle measures 290°, then it is a/an (1) Right angle (2) Obtuse angle (3) Reflex angle (4) Straight angle   67. A room is 2.5 m long and 5.5 m wide. Its area is (1) 14.75 Sq. m (2) 12.75 Sq. m (3) 137.5 Sq. m (4) 13.75 Sq. m   68. Which is equivalent to 11 meters? (1) 0.11 centimeters (2) 1.1 centimeters (3) 110 centimeters (4) 1100 centimeters   69. Given that A = 908010, B = 908001, C = 908100, D = 9080101, then which of the following option is true? (1) C > D > A > B (2) D > C > B > A (3) B < A < C < D (4) None of these   70. How many triangles can be seen in this drawing? (1) 3 (2) 5 (3) 6 (4) 7 (3) 10 (4) 2   71. Number of factors of 36 are (1) 9 (2) 8 (3) 10 (4) 2   72. The number of primes between 80 and 90 is (1) 0 (2) 1 (3) 2 (4) 3	65	110 · 1 · C · 1 · C · 1		1 ( )	
(1) Right angle(2) Obtuse angle(3) Reflex angle(4) Straight angle67. A room is 2.5 m long and 5.5 m wide. Its area is (1) 14.75 Sq. m(2) 12.75 Sq. m(3) 137.5 Sq. m(4) 13.75 Sq. m68. Which is equivalent to 11 meters? (1) 0.11 centimeters(2) 1.1 centimeters(3) 110 centimeters(4) 1100 centimeters69. Given that $A = 908010$ , $B = 908001$ , $C = 908100$ , $D = 9080101$ , then which of the following option is true? (1) $C > D > A > B$ (2) $D > C > B > A$ (3) $B < A < C < D$ (4) None of these70. How many triangles can be seen in this drawing? (1) 3 (2) 5 (3) 6 (4) 7(3) 10(4) 271. Number of factors of 36 are (1) 9(2) 8(3) 10(4) 272. The number of primes between 80 and 90 is (1) 0(3) 2(4) 3	05.		-	•	(4) 45635
(1) Right angle(2) Obtuse angle(3) Reflex angle(4) Straight angle67. A room is 2.5 m long and 5.5 m wide. Its area is (1) 14.75 Sq. m(2) 12.75 Sq. m(3) 137.5 Sq. m(4) 13.75 Sq. m68. Which is equivalent to 11 meters? (1) 0.11 centimeters(2) 1.1 centimeters(3) 110 centimeters(4) 1100 centimeters69. Given that $A = 908010$ , $B = 908001$ , $C = 908100$ , $D = 9080101$ , then which of the following option is true? (1) $C > D > A > B$ (2) $D > C > B > A$ (3) $B < A < C < D$ (4) None of these70. How many triangles can be seen in this drawing? (1) 3 (2) 5 (3) 6 (4) 7(3) 10(4) 271. Number of factors of 36 are (1) 9(2) 8(3) 10(4) 272. The number of primes between 80 and 90 is (1) 0(3) 2(4) 3		II I O	000 (1		
(1) 14.75 Sq. m (2) 12.75 Sq. m (3) 137.5 Sq. m (4) 13.75 Sq. m <b>68.</b> Which is equivalent to 11 meters? (1) 0.11 centimeters (2) 1.1 centimeters (3) 110 centimeters (4) 1100 centimeters <b>69.</b> Given that $A = 908010$ , $B = 908001$ , $C = 908100$ , $D = 9080101$ , then which of the following option is true? (1) $C > D > A > B$ (2) $D > C > B > A$ (3) $B < A < C < D$ (4) None of these <b>70.</b> How many triangles can be seen in this drawing? (1) 3 (2) 5 (3) 6 (4) 7 <b>71.</b> Number of factors of 36 are (1) 9 (2) 8 (3) 10 (4) 2 <b>72.</b> The number of primes between 80 and 90 is (3) 2 (4) 3	00.			(3) Reflex angle	(4) Straight angle
(1) 14.75 Sq. m (2) 12.75 Sq. m (3) 137.5 Sq. m (4) 13.75 Sq. m <b>68.</b> Which is equivalent to 11 meters? (1) 0.11 centimeters (2) 1.1 centimeters (3) 110 centimeters (4) 1100 centimeters <b>69.</b> Given that $A = 908010$ , $B = 908001$ , $C = 908100$ , $D = 9080101$ , then which of the following option is true? (1) $C > D > A > B$ (2) $D > C > B > A$ (3) $B < A < C < D$ (4) None of these <b>70.</b> How many triangles can be seen in this drawing? (1) 3 (2) 5 (3) 6 (4) 7 <b>71.</b> Number of factors of 36 are (1) 9 (2) 8 (3) 10 (4) 2 <b>72.</b> The number of primes between 80 and 90 is (3) 2 (4) 3	(7	A		-	
(1) 0.11 centimeters (2) 1.1 centimeters (3) 110 centimeters (4) 1100 centimeters   69. Given that $A = 908010$ , $B = 908001$ , $C = 908100$ , $D = 9080101$ , then which of the following option is true ? (1) $C > D > A > B$ (2) $D > C > B > A$ (3) $B < A < C < D$ (4) None of these   70. How many triangles can be seen in this drawing? (1) 3 (2) 5 (3) 6 (4) 7   71. Number of factors of 36 are (1) 9 (2) 8 (3) 10 (4) 2   72. The number of primes between 80 and 90 is (1) 0 (2) 1 (3) 2 (4) 3	07.				(4) 13.75 Sq. m
(1) 0.11 centimeters (2) 1.1 centimeters (3) 110 centimeters (4) 1100 centimeters   69. Given that $A = 908010$ , $B = 908001$ , $C = 908100$ , $D = 9080101$ , then which of the following option is true ? (1) $C > D > A > B$ (2) $D > C > B > A$ (3) $B < A < C < D$ (4) None of these   70. How many triangles can be seen in this drawing? (1) 3 (2) 5 (3) 6 (4) 7   71. Number of factors of 36 are (1) 9 (2) 8 (3) 10 (4) 2   72. The number of primes between 80 and 90 is (1) 0 (2) 1 (3) 2 (4) 3	68	Which is equivalent to	11 mators ?		
option is true? (1) $C > D > A > B$ (2) $D > C > B > A$ (3) $B < A < C < D$ (4) None of these 70. How many triangles can be seen in this drawing? (1) 3 (2) 5 (3) 6 (4) 7 71. Number of factors of 36 are (1) 9 (2) 8 (3) 10 (4) 2 72. The number of primes between 80 and 90 is (1) 0 (2) 1 (3) 2 (4) 3	00.	-		(3) 110 centimeters	(4) 1100 centimeters
option is true? (1) $C > D > A > B$ (2) $D > C > B > A$ (3) $B < A < C < D$ (4) None of these 70. How many triangles can be seen in this drawing? (1) 3 (2) 5 (3) 6 (4) 7 71. Number of factors of 36 are (1) 9 (2) 8 (3) 10 (4) 2 72. The number of primes between 80 and 90 is (1) 0 (2) 1 (3) 2 (4) 3	69	Given that $A = 90801$	0 B = 908001 C = 90	)8100 D = 9080101 th	en which of the following
<b>70.</b> How many triangles can be seen in this drawing?   (1) 3   (2) 5   (3) 6   (4) 7 <b>71.</b> Number of factors of $36$ are   (1) 9 (2) 8   (3) 10 (4) 2 <b>72.</b> The number of primes between 80 and 90 is   (1) 0 (2) 1   (3) 2 (4) 3	07.	option is true ?			
(1) 3 (2) 5   (3) 6 (4) 7 <b>71.</b> Number of factors of 36 are (3) 10   (1) 9 (2) 8   (3) 10 (4) 2 <b>72.</b> The number of primes between 80 and 90 is (3) 2   (1) 0 (2) 1   (3) 2 (4) 3		(1) $C > D > A > B$	(2) $D > C > B > A$	(3) $B < A < C < D$	(4) None of these
(2) 5 (3) 6   (4) 7 (4) 7 <b>71.</b> Number of factors of 36 are (3) 10   (1) 9 (2) 8 (3) 10 <b>72.</b> The number of primes between 80 and 90 is (1) 0 (2) 1   (1) 0 (2) 1 (3) 2 (4) 3	70.	How many triangles ca	an be seen in this drawir	ıg?	
(3) 6 (4) 7 <b>71.</b> Number of factors of 36 are (1) 9 (2) 8 (3) 10 (4) 2 <b>72.</b> The number of primes between 80 and 90 is (1) 0 (2) 1 (3) 2 (4) 3				$\searrow$	
<b>71.</b> Number of factors of $36 \text{ are}$ (1) 9 (2) 8 (3) 10 (4) 2 <b>72.</b> The number of primes between 80 and 90 is (3) 2 (4) 3					
(1) 9 (2) 8 (3) 10 (4) 2   72. The number of primes between 80 and 90 is (1) 0 (2) 1 (3) 2 (4) 3		(4) 7			
<b>72.</b> The number of primes between 80 and 90 is (1) 0 (2) 1 (3) 2 (4) 3	71.	Number of factors of 3	6 are		
(1) 0 (2) 1 (3) 2 (4) 3		(1) 9	(2) 8	(3) 10	(4) 2
	72.	The number of primes	between 80 and 90 is		
Page 6 of 8		(1) 0	(2) 1	(3) 2	(4) 3
					Page 6 of 8



73.	What is one-fourth of a right angle?				
	(1) 22°	(2) 22.5°	(3) 45°	(4) 60°	
74.	. How many sides does a quadrilateral have ?				
	(1) 3	(2) 4	(3) 5	(4) 6	

**75.** Find the perimeter of the given figure.





Space for rough work